Name

# Skip Counting by 5s

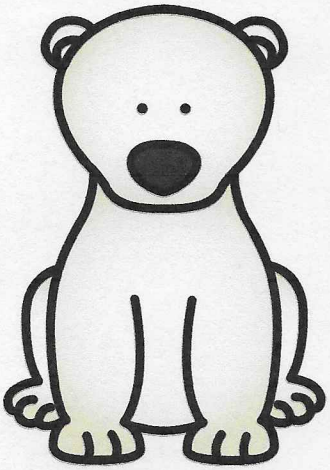

5

20

35

55

80

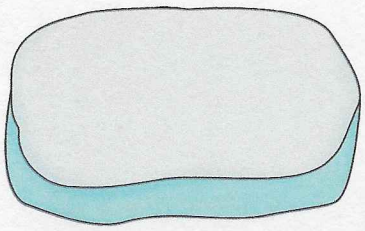

©RoyalBaloo.com

Count by 5's trace and write missing numbers.

Name

# Arctic Animal Addition

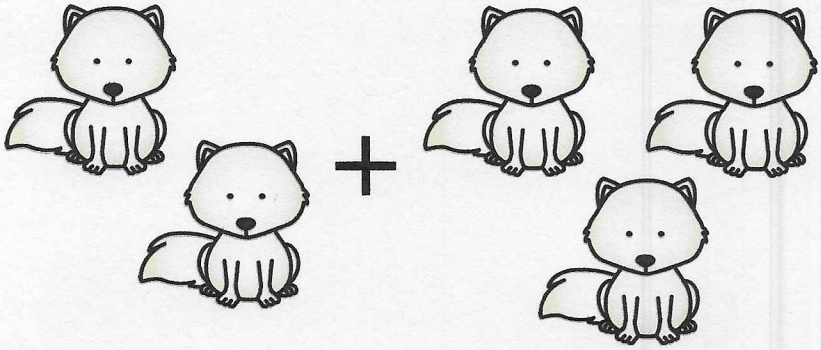

___ + ___ = ___

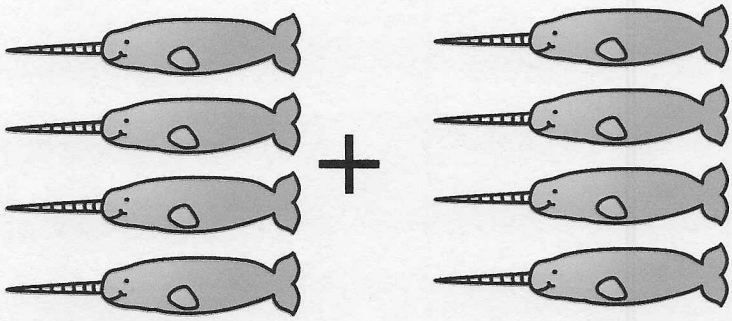

___ + ___ = ___

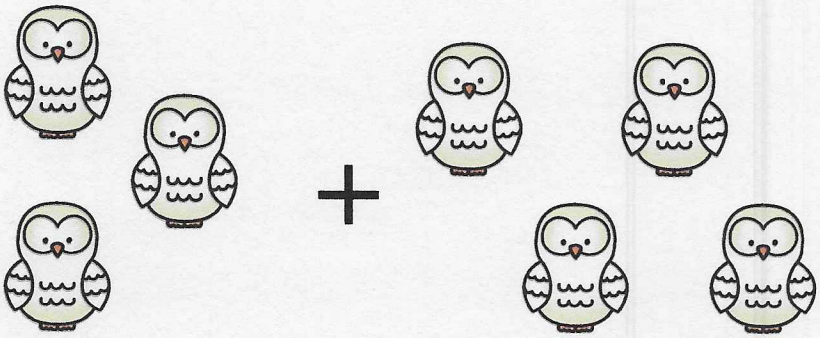

___ + ___ = ___

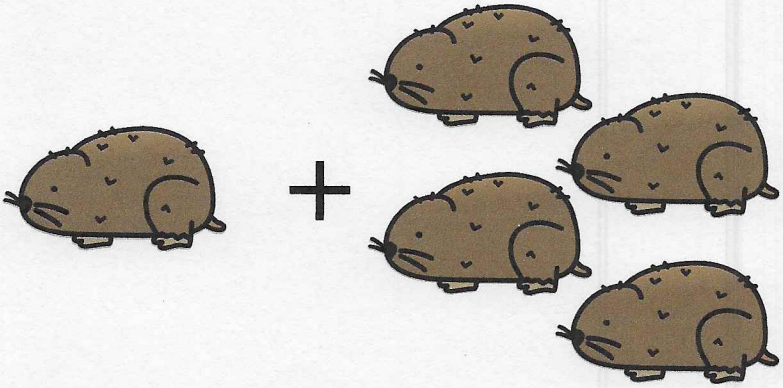

___ + ___ = ___

©RoyalBaloo.com

Count the animals - write a number sentence with the addends and show the sum in box.